End Behavior of Polynomial Functions
Student Activity

Name _____
Class _____

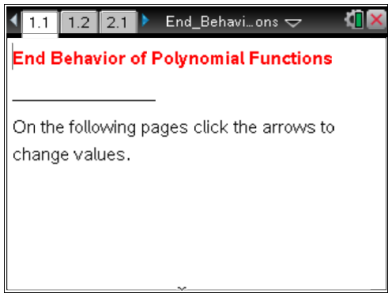

Open the TI-Nspire document *End_Behavior_of_Polynomial_Functions.tns*.

In this activity, you will examine several power and polynomial functions to determine their similarities and differences and the characteristics of their end behavior. You will then make connections between these power functions and polynomial functions and write their end behaviors using limit notation.

Move to page 1.2.

1. Click the slider arrows on the left side of the screen to see the graphs of various power functions in the form $y = x^a$.

   a. As you scroll through the functions, describe the similarities and differences that you see.

   b. As you look at the various graphs of the power functions, answer the following.
      i. What happens to the value of the function as x increases without bound ($x \to \infty$)?

      ii. Give a mathematical explanation to describe the behavior of the graph.

      iii. Write your explanation using limit notation.

   c. Again, look at the various graphs, and as x decreases without bound ($x \to -\infty$), answer the following.
      i. What happens to the y-values?

      ii. Explain this behavior mathematically.

      iii. Write your explanation using limit notation.

©2011 -2024 Texas Instruments Incorporated

Move to page 2.1.

2. Click the slider arrows on the left side of the screen to see the graphs of additional power functions.
   a. How do these power functions differ from the functions with a positive coefficient on page 1.2?

   b. As x increases without bound ($x \to \infty$), what happens to the y-values?

3. Using limit notation, write a general statement about the end behavior of power functions.

Move to page 3.1.

4. A polynomial function is a sum of power functions whose exponents are non-negative integers. For graph #1, what parent power function, with the same end behavior, do you expect this polynomial function to resemble? Why?

5. Click the slider arrows labeled “zoom” and zoom out.
   a. As you zoom out, what do you predict will happen to the shape of the graph? Was your prediction correct?

   b. Discuss the similarities and differences between the polynomial function and the power function.

6. Click the slider arrows labeled “graph.” Zoom out each of the graphs. By looking at the equation of a polynomial function, how do you determine which power function the graph will resemble? Explain your reasoning.

©2011 -2024 Texas Instruments Incorporated

7. Does the end behavior of each graph follow the limit notation general statements written in number three? Explain your answer.

8.

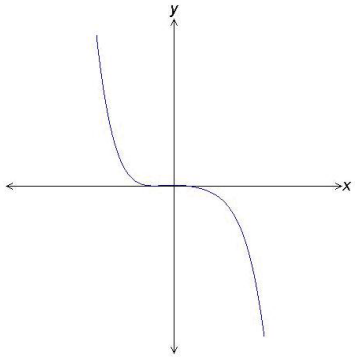

The graph of a polynomial function is shown.

   a. Write a possible equation that models the function.

   b. Explain your reasoning.

9. For a polynomial function f, $\lim_{x \to -\infty} f(x) = -\infty$ and $\lim_{x \to \infty} f(x) = -\infty$. Describe the degree and leading coefficient of $f(x)$.

©2011 -2024 Texas Instruments Incorporated